Nombres et quantités: de 0 à 50

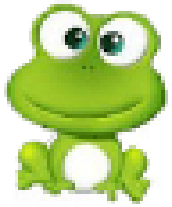

1 Trouve le nombre qui vient avant et celui qui vient après

	48	
	41	
	45	

	40	
	43	
	49	

2 Dessine le nombre en barres

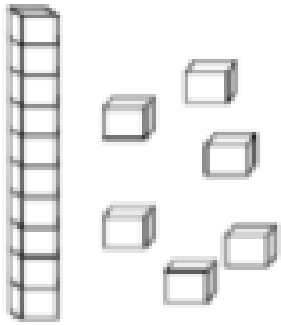

16

45

47

48